Addition by counting forwards along a number line

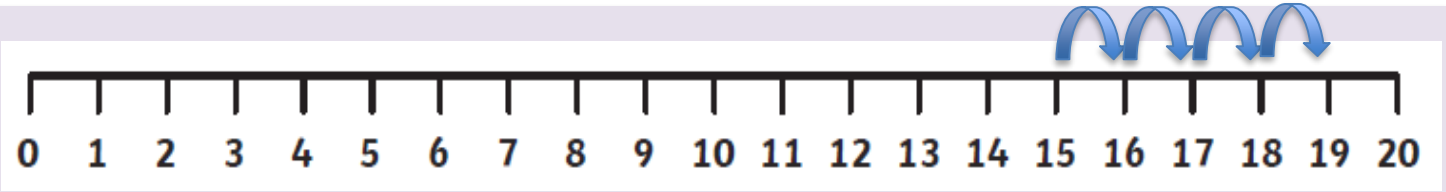

15 + 5 = 20

Pictorial Representations for Addition and Subtraction

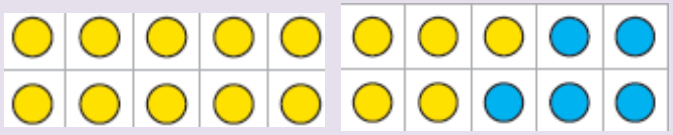

15 + 5 = 20

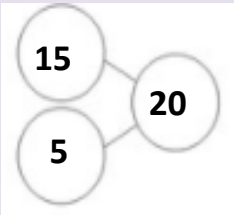

20 - 5 = 15

15 + 5 = 20
5 + 15 = 20

20 = 15 + 5
20 = 5 + 15

20 - 5 = 15
20 - 15 = 5

15 = 20 - 5
5 = 20 - 15

Subtraction by counting backwards along a number line

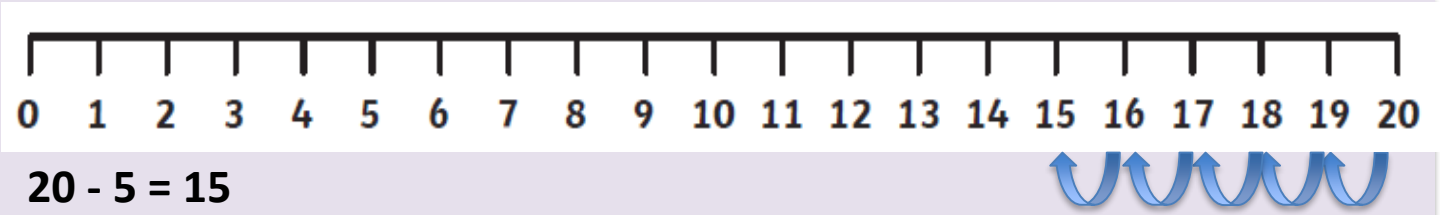

20 - 5 = 15

Vocabulary

addition
add
altogether
total
plus
the sum of
more than
subtraction
subtract
take away
minus
difference
less than
equals
same as